UNIT 1

Cumulative Practice

Name: _____

Set 1: Number Partners for 10

Fill in the blanks to make the equations true.

1. 7 + ... = 10
2. 5 + ... = 10
3. ..... + 2 = 10
4. 10 − 4 = ...
5. 10 − ..... = 3
6. 10 − ..... = 1

Set 2: Add and Subtract in Word Problems

Fill in the blanks to solve the problems.

1. 2 cats sit on a rock. More cats come. Now there are 5 cats on the rock. How many more cats came?

   2 + ... = 5

   ..... more cats came.

2. Liam has some beads. His friend gives him 2 more beads. Now Liam has 9 beads. How many beads did Liam have to start?

   ..... + 2 = ...

   Liam had ..... beads to start.

3. Kim has 8 crayons. She gives some away. Now she has 3 crayons. How many does she give away?

   8 − ..... = 3

   Kim gives away ..... crayons.

4. There are 9 pencils. There are 3 markers. How many more pencils are there?

   9 − ..... = ...

   ..... more pencils.

©Curriculum Associates, LLC Copying is not permitted.

Downloaded by A. Longlet. This resource expires on 6/30/2024.

Set 3: Write True Equations

Find partners with equal totals. Complete the equations.

1

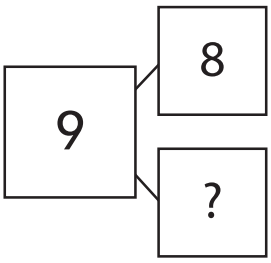

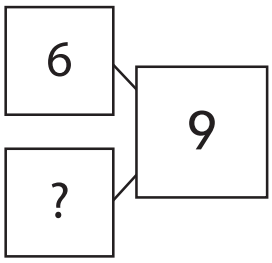

9 = 8 + ... 6 + ... = 9

8 + ... = ... + ...

Set 4: Make a Ten to Add or Subtract

Make a ten to solve the problems.

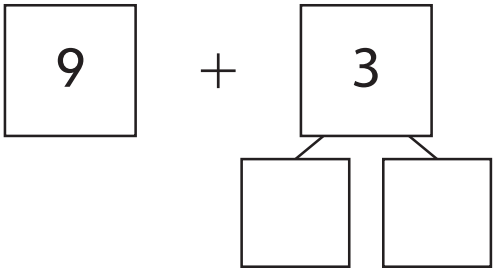

1 9 + 3 = ?

10 + ... = ...

9 + 3 = ...

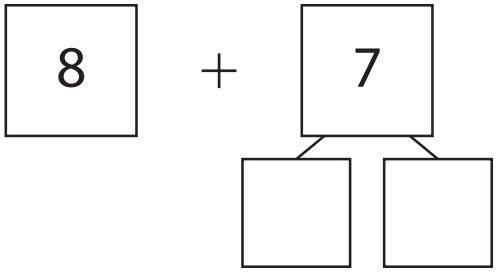

2 8 + 7 = ?

10 + ... = ...

8 + 7 = ...

3 13 − 6 = ?

6 + ... = 10

10 + ... = 13

6 + ... = 13

So, 13 − 6 = ...

4 15 − 9 = ?

9 + ... = 10

10 + ... = 15

9 + ... = 15

So, 15 − 9 = ...

5 17 − 8 = ?

8 + ... = 10

10 + ... = 17

8 + ... = 17

So, 17 − 8 = ...

©Curriculum Associates, LLC Copying is not permitted.

Downloaded by A. Longlet. This resource expires on 6/30/2024.

Name: _____

Set 5: Add Three Numbers

Fill in the blanks to solve the problems.

1. 7 people are at a party. 4 more people come. Then 7 more people come.

   How many people are at the party now?

   ..... + ... + ... = ... people

2. Emma has 4 blue beads, 2 red beads, and 8 green beads.

   How many beads does Emma have?

   ..... + ... + ... = ... beads

3. Find 5 + 5 + 8.

   ..... + ... = 10

   10 + ... = ... 5 + 5 + 8 = ...

Set 6: Find the Unknown Number

Find the missing numbers.

1. ..... + 3 = 11
2. 9 + ... = 13
3. 7 + 5 = ...
4. 15 − 8 = ...
5. ..... − 6 = 8
6. 16 − 7 = ...

Set 7: Compare Numbers

Write <, >, or = in the circle.

1. 72 ◯ 72
2. 50 ◯ 54
3. 61 ◯ 64
4. 39 ◯ 45
5. 29 ◯ 28
6. 65 ◯ 55

©Curriculum Associates, LLC Copying is not permitted.

Downloaded by A. Longlet. This resource expires on 6/30/2024.

Set 8: Add and Subtract Tens

Fill in the blanks.

1. Find 20 + 70.

   ..... tens + ... tens = ... tens

   20 + 70 = ...

2. Find 40 + ? = 60.

   ..... tens + ... tens = ... tens

   40 + ... = 60

3. Find 80 − 30.

   ..... tens − ..... tens = ... tens

   80 − 30 = ...

4. 10 less than 88 is .....

5. 10 more than 32 is .....

6. 10 more than 45 is .....

7. 10 less than 24 is .....

Set 9: Compare Length

Fill in the blanks.

1. 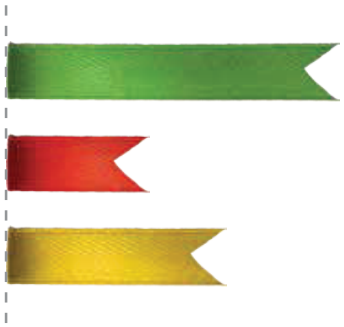

   The ..... ribbon is longest.

   The ..... ribbon is shortest.

2. Tina is taller than Jamal. Zach is shorter than Jamal.

   Tina is ..... than Zach.

   Zach is ..... than Tina.

©Curriculum Associates, LLC Copying is not permitted.

Downloaded by A. Longlet. This resource expires on 6/30/2024.